Reflection and Refraction

Goal: To study the reflection of light by a flat surface and to study the refraction of light through straight and curved surfaces.

Lab Preparation

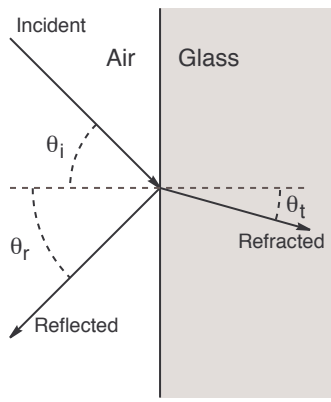

Figure 1

When light travelling through air encounters a different material, part of the light energy is reflected back into the air and part of it is transmitted into the glass, experiencing an abrupt change in direction at the glass surface (Figure 1). This change in direction of the transmitted light is refraction. Directions of the light rays are specified with respect to a line drawn normal to the glass surface (called the normal line). Figure 1 shows an incident light ray, and the resulting reflected and refracted rays.

Here, θ_i is the angle of incidence, θ_r is the angle of reflection, and θ_t is the angle of refraction. Note that all angles are measured from the normal line.

Law of reflection. The law of reflection states the angle of incidence is equal to the angle of reflection. Thus

$$\theta_i = \theta_r.$$

Law of refraction. Snell's law relates the angle of incidence to the angle of refraction. Snell's law is stated as

$$n_1 \sin\theta_1 = n_2 \sin\theta_2$$

or

$$n_1 \sin\theta_i = n_2 \sin\theta_t$$

Here, n_1 and n_2 refer to the indices of refraction of the two materials or in other words their optical densities. The index of refraction in air is $n_{air} = 1.00$. In this lab your light will start in air so you will know n_1. During the lab you will attempt to measure the angles (θ_i and θ_t) and use these to determine the index of refraction of the given material (n_2).

Equipment

Lasers. A laser will be used in this lab to trace light rays. Lasers provide high intensity light so they must be handled very carefully in lab. Never look directly into the laser light and be very careful that it is not pointing at other people in the lab.

Procedure

I. The law of reflection

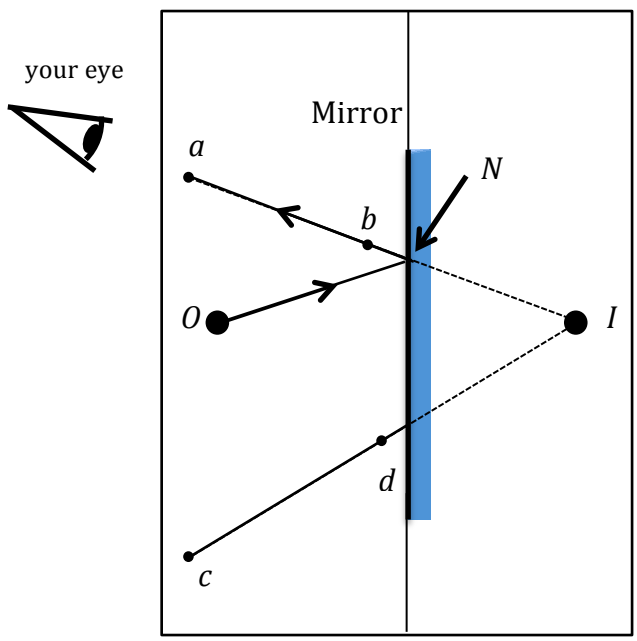

Figure 2

Consider light rays coming from an object, *O* (see Figure 2). Each ray that falls on a mirror produces a reflected ray. These reflected rays, when extended back into the region behind the mirror, intersect at point *I* called the image. We wish to locate experimentally the position of the image.

A. Using a sharp pencil, draw a line down the center of a sheet of plain paper parallel to its long edge. Set the front edge of the mirror on the pencil line (the front side is the reflecting side of these mirrors). Insert a pin (make sure it is vertical) at *O*, about 2 or 3 cm from the edge of the page. This will be your object.

B. You want to locate the image of *O* in the mirror. With one eye closed look with the other at the image *I* in the mirror (Figure 2). Keep your eye at least 1/2 meter away from the mirror. Place two pins at points *a* (near the edge of the paper) and *b* (near the mirror) so these points, your eye, and the image of object *O* are all in the same line (see Figure 2). When the alignment is perfect, the two pins *a* and *b* will exactly cover up the image

of object *O* since all are in the same line. Remove the pins and label each of these pin holes with the number 1.

C. Repeat the process in part B two more times with your eye at different locations. Do this one more time on the same side of the object, as done in part B, and repeat the process on the other side of the object (such as points *c* and *d* in Figure 2). Remove the pins each time and label the associated pinholes in the paper with 2's, 3's, and 4's. Make sure at least two of your cases will have angles of incidence of 30° or more.

D. Remove the mirror from your paper and draw the following lines for ray set 1 (the pin holes for *a* and *b* labeled 1).
   1. Draw a solid line through the pin holes *a* and *b* to the line that represents the mirror (shown in Figure 2 at point *N*).
   2. Draw a solid line from the object *O* (you can remove the object and use its pinhole) to point *N* (shown in Figure 2).
   3. You now have a pair of incident and reflected rays like those shown in Figure 1. Using a protractor, construct a normal line to the mirror at point *N*. Measure the angle of incidence and the angle of reflection. Record these values in a table similar to the one below. Repeat this process for the remaining three ray sets. Do your measurements support the law of reflection?

Ray Set	θ_i	θ_r
1		
2		
3		

   4. Extend the four <u>reflected</u> rays back into the region behind the mirror with a dashed line (see Figure 2 again). Ideally, these lines will all intersect at a single point indicating the location of the image *I*. Because of error in precisely aligning pins and images, all four lines may not intersect at the same place. Draw the smallest circle that includes all points of intersection between the lines. Take the center of this circle as the best average location of the image. Measure and record the distance from mirror to image and from mirror to object. Are these distances the same? Comment on any error.

   5. For an alternative method of locating a mirror image carry out the following steps. Place the mirror back on the line and place a pin back in the object location at *O*. Remove all other pins. Look into the mirror at the image of *O*. Now, look over the top of the mirror at a second pin held in your hand behind the mirror. You should be able to see this second pin and the image of *O* in the mirror at the same time. We want to place this second pin at the location of the image *I*. To do this, move your head from side to side; adjust the second pin so there is no relative motion between this second pin and the image of the pin at *O*. In other words, when you move your head side to side the second pin

and the image of the pin at *O* should move together back and forth together as you move your head. If one moves more than the other you need to adjust the second pin.

When adjustment is perfect, insert the second pin in the board. Check again by moving your head a lot from side to side. If there is no relative motion between the second pin the image of the pin at *O*, we say there is no "parallax" and the second pin and the image of the pin at *O* are at the same place. Mark this location on your page and label it "Image – parallax method."

II. <u>The law of refraction - Snell's law</u>

***Never look directly into the laser beam or aim it at another person. Please handle carefully.**

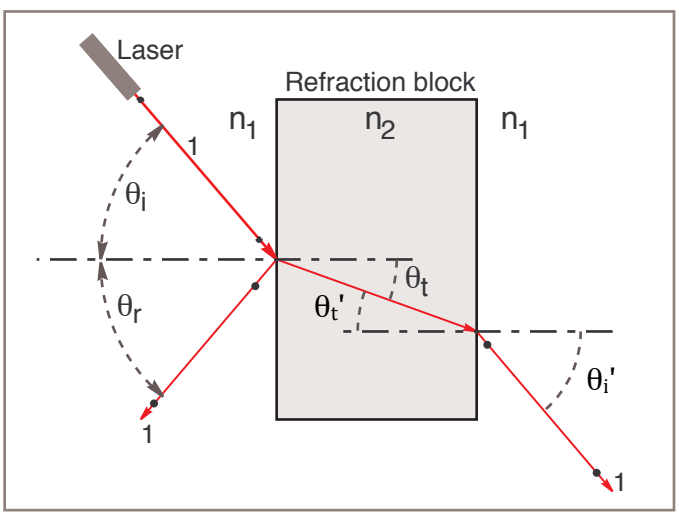

Figure 3

A laser can be used to observe the path taken by light-rays passing through different media. A block of Plexiglas will play the role of the refraction block shown in Figure 3. A small portion of the laser light is scattered as it passes through the block, making the path evident. Outside the Plexiglas the laser beam can be traced using pins.

A. Center the Plexiglas block on a sheet of paper as in Figure 3 and draw a careful outline of the block on the paper.

B. Set the laser up so it enters the glass at an angle of incidence of about 50° (θ_i in the Figure 4).

C. Follow the refracted ray as it <u>exits</u> the block into the air on the other side of the block. Use a pin to follow the beam in air and punch small holes in the paper at two widely separated points along the ray exiting the block. Take

care to keep the pin vertical. Put one hole near the block and one further away (dots are shown in Figure 3).

D. Repeat this process for the reflected ray (the incident light ray hits the block and some of the light reflects off). Once again put two small holes in the paper, one close to the block and one further away.

E. Repeat this process one more time for the incident ray (from the laser to the block).

F. Remove the block and use the holes to draw the incident ray, reflected ray, the ray through the block, and the refracted ray.

G. Where the incident ray enters the block, construct a normal to the block surface. Measure the angle of incidence, θ_i, and the angle of the refracted transmitted ray in the block, θ_t. Repeat this process where the ray exits the block (construct a normal and measure θ_t 'and θ_i '). Record these values as trial 1 in tables similar to the ones below.

H. For each case (light entering and light leaving) use the angles and Snell's law to find the index of refraction of the Plexiglas block. Assume that $n_{\text{air}} = 1.00$.

Light Entering

Trial	θ_i	θ_t	n
1			
2			

Light Leaving

Trial	θ_i '	θ_t '	n
1			
2			

I. Carefully put the block back in the outline and repeat steps B through H with an angle of about 70°. Make sure that each incident ray enters the block at a different spot along the edge of the block (so don't have it enter where the 50° incident ray entered). Also, make sure each trials 1 and 2 are labled on your sheet.

III. <u>Focal length of a convex lens</u>

Use the laser and a Plexiglas convex lens segment to measure the paths taken by a series of parallel rays incident from one side of the lens.

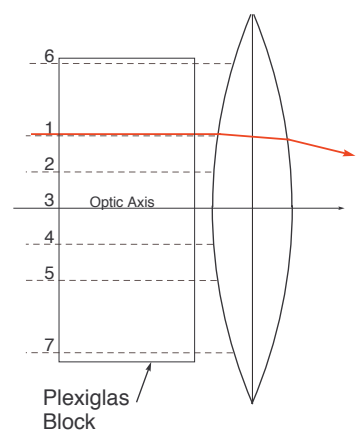

Figure 4

A. Place the lens on a sheet of paper with a template for the lens (provided in lab and similar to Figure 4). Be sure that the lens is carefully aligned with the template. Fix the paper to the optics pin board with two pins at diagonal corners. Do not move or bump the lens once it is properly positioned.

B. Position the laser so the beam precisely follows dashed line 1 of the template. To better align the incoming laser beam with the lines on the template place a rectangular Plexiglas block on the template between the laser and convex lens. Make sure the face of the block that the laser beam enters is perpendicular to the template lines. Then, sighting directly down, you can make fine adjustments to the laser's position to get the laser beam correctly aligned with each line in the template. Poor results will be obtained if the alignment is not done very carefully.

C. For the incident ray 1 use a pin to follow and mark the path of the beam after it passes through the lens. Make two pin holes in the paper. Put one pin hole very near the lens and the second near the distant edge of the paper to create as long a line as possible. Label each pin hole with a 1.

D. Repeat this process for rays 2 through 7.

E. After all rays have been traced and marked, remove the lens and the paper from the board. Draw line segments using the pin holes from the lens edge to the paper's edge showing each outbound ray.

F. The focal length of the lens is the distance from the center of the lens to the point along the optical axis where the rays converge, the focal point. The five inner rays should all converge at nearly the same location. Measure and record the focal length of the lens based on the convergence point of these five rays.

G. The two outermost rays (6 and 7) may cross the optical axis at a substantially different location due to spherical aberration of the lens. How far from the focal point, determined from the five inner rays, do the outer rays cross the optical axis?

***When finished with your lab clean up your lab station.**

Homework

1. Determine your average value for the index of refraction of your Plexiglas block from part II.

2. Use the average value found in Homework #1 to determine the speed of light through the Plexiglas block.

3. In part II, would the values of θ_t increase, decrease, or remain the same if the index of refraction of the block was higher? Explain.

4. Suppose you did part II with the whole set up in water rather than in air. Would the values of θ_t increase, decrease, or remain the same? Explain.